CHAPTER 6

# 1 Using Doubling to Multiply

**Goal** **Use repeated addition and doubling to multiply.**

**1. a)** 3 + 3 + 3 + 3 + 3 + 3 + 3 + 3 = 24

**b)** Skip count by 3s to 24.

3, 6, 9, 12, 15, 18, 21, 24

**c)** How many 3s did you count? 8

**d)** How much is 8 × 3? 24

**e)** How much is 8 × 6? 48

**At-Home Help**

10 + 10 + 10 + 10 + 10 is **repeated addition**.

10 + 10 + 10 + 10 + 10 = 5 × 10

10, 20, 30, 40, 50 is **skip counting**.

10 + 10 and 2 × 10 show **doubling**.

**2.** Find each product.

**a)** 2 × 8 = 16 **c)** 5 × 7 = 35 **e)** 3 × 6 = 18

**b)** 4 × 8 = 32 **d)** 10 × 7 = 70 **f)** 6 × 6 = 36

**3.** Write a multiplication equation.

**a)** 8 + 8 + 8 + 8 + 8 5 x 8 = 40

**b)** four 7s 4 x 7 = 28

**c)** 9 + 9 + 9 3 x 9 = 27

**d)** five 4s 5 x 4 = 20

**4.** Use any strategy to find each product.

**a)** 3 × 4 = 12 **c)** 2 × 9 = 18

**b)** 6 × 4 = 24 **d)** 4 × 9 = 36

**5. a)** How many days are in 1 week? 7

**b)** How many full weeks of summer holidays do you have? For example, 9.

**c)** How many days is the number of weeks in part b)?

For example, for number of weeks in part b), 63.

Copyright © 2004 Nelson

CHAPTER 6

# 2 Sharing and Grouping

**Goal** **Use 2 meanings for division to solve problems.**

**1.** Circle the correct answer.

⁝⁝ ⁝⁝ ⁝⁝ shows

**A.** 12 ÷ 4 = 3 **C.** 16 ÷ 2 = 8

**B.** 16 ÷ 4 = 4 **D.** 16 ÷ 8 = 2

**2.** Write and solve the division equation.

**a)** There are 36 bottles with 6 bottles in each box. How many boxes are there?

36 ÷ 6 = 6

**b)** There are 27 plants with 3 plants in each pot. How many pots are there?

27 ÷ 3 = 9

**c)** 8 students share 32 pieces of paper equally. How many pieces does each student get?

32 ÷ 8 = 4

**At-Home Help**

Division can have 2 meanings.

**Sharing**
When you know the number of groups, you can find how many are in each group's share.

24 books to be shared among 6 groups:
24 ÷ 6 = 4
There are 4 books for each group.

**Grouping**
When you know each group's share, you can find the number of groups.

24 books with 4 books to a group:
24 ÷ 4 = 6
6 groups get books.

**3.** Complete each division equation.

**a)** 14 ÷ 7 = 2 **c)** 21 ÷ 3 = 7 **e)** 24 ÷ 3 = 8

**b)** 35 ÷ 5 = 7 **d)** 48 ÷ 6 = 8 **f)** 45 ÷ 9 = 5

**4.** There are 24 cookies in a box.
Each person gets the same number of cookies.
Each person gets at least 3 cookies.
What is the greatest number of people that can share the cookies?

8 people


Copyright © 2004 Nelson

CHAPTER 6

# 3 Division and Multiplication

**Goal** **Relate multiplication to division.**

**1.** Complete each division equation.
Then write a related multiplication equation.

**a)** 12 ÷ 3 = 4 4 × 3 = 12

**b)** 21 ÷ 7 = 3 3 x 7 = 21

**c)** 32 ÷ 8 = 4 4 x 8 = 32

**d)** 27 ÷ 3 = 9 9 x 3 = 27

**2.** Complete each multiplication equation.
Then write a related division equation.

**a)** 4 × 5 = 20 20 ÷ 5 = 4

**b)** 3 × 8 = 24 24 ÷ 8 = 3

**c)** 6 × 6 = 36 36 ÷ 6 = 6

**d)** 4 × 7 = 28 28 ÷ 7 = 4

**At-Home Help**

Multiplication and division are related. Multiplication can be used to check division.

12 ÷ 4 = 3

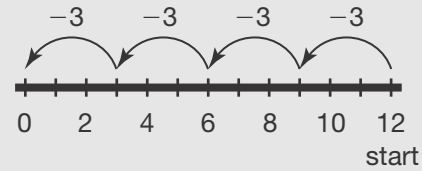


4 × 3 = 12

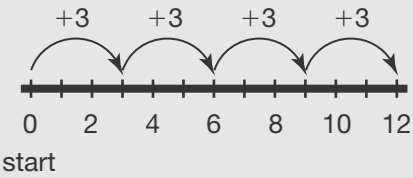


**3.**

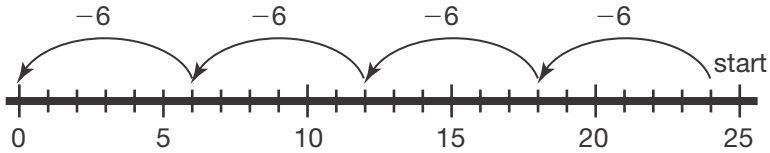

**a)** Write a division equation for the number line. 24 ÷ 6 = 4

**b)** Write a related multiplication equation. 6 x 4 = 24

**4.** $12 is shared equally among 4 children. How much money does each child receive? Check your answer by multiplying.

$3

3 x 4 = 12

**5.** Sal earned $25 for working 5 hours. Joe earned $16 for working 4 hours. Who earned the most in an hour? Check your answer by multiplying.

Sal earned the most.

5 x 5 = 25 4 x 4 = 16

Copyright © 2004 Nelson

CHAPTER 6

# 4 Arrays for Fact Families

**Goal** **Describe arrays using fact families.**

**1.** Write the fact family for each array.

**a)** X X X X 4 × 3 = 12
X X X X 3 × 4 = 12
X X X X 12 ÷ 4 = 3
12 ÷ 3 = 4

**b)** X X X X X X 3 x 6 = 18
X X X X X X 6 x 3 = 18
X X X X X X 18 ÷ 3 = 6
18 ÷ 6 = 3

**c)** X X X X X 4 x 5 = 20
X X X X X 5 x 4 = 20
X X X X X 20 ÷ 5 = 4
X X X X X 20 ÷ 4 = 5

**At-Home Help**

2 multiplication facts and 2 division facts that describe the same array are a **fact family**.

X X X X
X X X X

2 × 4 = 8 8 ÷ 2 = 4
4 × 2 = 8 8 ÷ 4 = 2

**2.** Draw an array for each multiplication. Then write the product.

**a)** 3 × 8

XXXXXXXX
XXXXXXXX
XXXXXXXX
24

**b)** 7 × 3

XXX
XXX
XXX
XXX
XXX
XXX
XXX
21

**3.** Use the given fact to write the whole fact family.

**a)** 5 × 6 = 30 6 x 5 = 30 30 ÷ 6 = 5 30 ÷ 5 = 6

**b)** 24 ÷ 6 = 4 24 ÷ 4 = 6 6 x 4 = 24 4 x 6 = 24

**4.** Sometimes a fact family does not have 4 related facts. Show an example. Answers will vary. For example:

4 x 4 = 16
16 ÷ 4 = 4


Copyright © 2004 Nelson

CHAPTER 6
5

# Using Facts to Multiply Larger Numbers

**Goal** **Use basic facts, patterns, and mental math to multiply.**

**1.** Find the products.

**a)** $3 \times 3 =$ 9
**b)** $3 \times 30 =$ 90
**c)** $3 \times 300 =$ 900
**d)** $4 \times 8 =$ 32
**e)** $4 \times 80 =$ 320
**f)** $4 \times 800 =$ 3200
**g)** $4 \times 5 =$ 20
**h)** $4 \times 50 =$ 200
**i)** $4 \times 500 =$ 2000
**j)** $6 \times 3 =$ 18
**k)** $6 \times 30 =$ 180
**l)** $6 \times 300 =$ 1800

**2.** Find the products.

**a)** $2 \times 40 =$ 80
**b)** $4 \times 20 =$ 80
**c)** $3 \times 700 =$ 2100
**d)** $3 \times 600 =$ 1800
**e)** $5 \times 8000 =$ 40 000
**f)** $7 \times 3000 =$ 21 000

**At-Home Help**

To find the product of large numbers, use basic facts, patterns in multiplying by 10 and 100, and mental math.

$3 \times 40 = 120$

Think:
$3 \times 4$ tens
$=$ 12 tens
$=$ 1 hundred 2 tens
$= 120$

$3 \times 400 = 1200$

Think:
$3 \times 4$ hundreds
$=$ 12 hundreds
$=$ 1 thousand 2 hundreds
$= 1200$

**3.** Circle the correct answer.

**a)** $6 \times 40 =$
**A.** 2400 **B.** 24 **C.** 240 **D.** 100

**b)** $7 \times 500 =$
**E.** 3500 **F.** 35 000 **G.** 1200 **H.** 350

**c)** $5 \times 9000 =$
**A.** 450 **B.** 14 000 **C.** 45 000 **D.** 4500

**4. a)**

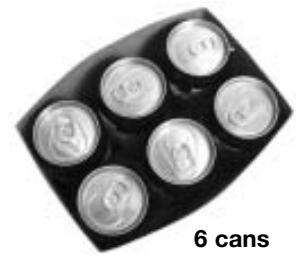

How many cans are in 50 boxes? Show your work.

300 cans

6 cans

**b)**

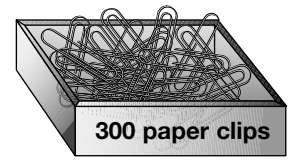

How many paper clips are in 7 boxes? Show your work.

2100 paper clips

300 paper clips

Copyright © 2004 Nelson

# 6 Solve Problems by Making Models

**Goal** **Make models to solve problems.**

**You will need 20 toothpicks, 20 buttons, or any 20 small objects of the same kind.**

**Make a model to answer each question. Then draw a picture to record your work.**

**1.** Show all the possible arrays for 10 cars.

XXXXXXXXXX  X X X X X
X X X X X

**2.** Show all the possible arrays for 20 cars.

XXXXXXXXXXXXXXXXXXXX

X X X X X X X X X X  X X X X X
X X X X X X X X X X  X X X X X
X X X X X
X X X X X
X X X X X

**3.** 2 out of every 6 cars are new cars.
Out of 18 cars, how many cars are new?

XX~~XXXX~~  XX~~XXXX~~  XX~~XXXX~~

6 out of 18 cars are new.

**4.** Amy had toy cars. She gave away her toy cars to Matt, Shani, and Vinh. They got 5 cars each. How many toy cars did Amy have?

XXXXX  XXXXX  XXXXX
Matt  Shani  Vinh

Amy had 15 cars.

## At-Home Help

Making a model can help you to solve a problem.

1 out of every 5 cars is a 2-door model. Out of 15 cars, how many are 2-door models?

You can use 15 toothpicks to model 15 cars.
Make groups of 5.

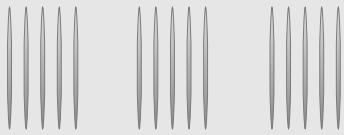

Then select 1 toothpick from each group.

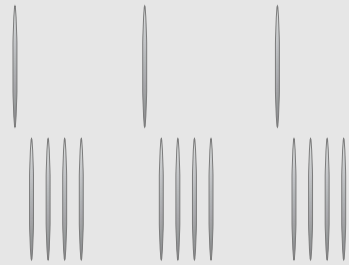

So 3 out of 15 cars are 2-door models.


Copyright © 2004 Nelson

CHAPTER 6

# 7 Halving Strategies: Facts with 5 and 10

**Goal** **Find patterns in multiplication and division facts with 5 and 10.**

**1.**

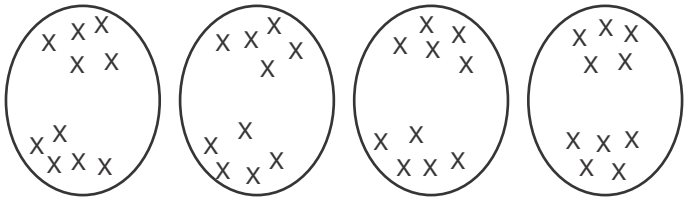

Show how 8 groups of 5 is the same as 4 groups of 10.

**At-Home Help**

You can use the **halve and double** strategy find another fact using an easier fact.

$6 \times 5 = 30$ is the same as $3 \times 10 = 30$ because 3 is half of 6 and 10 is double 5.

**2.** Complete this Halve and Double table.

| Multiply an even number by 5 | Halve the even number and multiply by 10 | Product |
|---|---|---|
| $2 \times 5$ | $1 \times 10$ | 10 |
| 4 x 5 | 2 x 10 | 20 |
| 6 x 5 | 3 x 10 | 30 |
| 8 x 5 | 4 x 10 | 40 |
| 10 x 5 | 5 x 10 | 50 |
| 12 x 5 | 6 x 10 | 60 |
| 14 x 5 | 7 x 10 | 70 |
| 16 x 5 | 8 x 10 | 80 |
| 18 x 5 | 9 x 10 | 90 |

**3.** How could you use the table in Question 2 to find $7 \times 5$?

For example, 7 is halfway between 6 and 8, so 7 x 5 will be halfway between 30 and 40, or 35.

**4.** Complete.

**a)** $6 \times 5 =$ 30

**b)** $6 \times 50 =$ 300

**c)** $6 \times 500 =$ 3000

**d)** $5 \times 80 =$ 400

**e)** $5 \times 800 =$ 4000

**f)** $5 \times 8000 =$ 40 000

**g)** $20 \div 10 =$ 2

**h)** $20 \div 5 =$ 4

Copyright © 2004 Nelson

CHAPTER 6

# 8 Adding On: Facts with 3 and 6

**Goal** **Use addition strategies to multiply and divide with 3 and 6.**

**1.** Answer only the questions that are 3 or 6 facts.

$3 \times 3 =$ 9

$8 \times 9 =$ _____

$7 \times 0 =$ _____

$6 \times 7 =$ 42

$3 \times 7 =$ 21

$21 \div 3 =$ 7

$6 \times 5 =$ 30

$5 \times 7 =$ _____

$4 \times 9 =$ _____

$3 \times 8 =$ 24

$42 \div 6 =$ 7

$18 \div 3 =$ 6

$2 \times 8 =$ _____

$12 \div 3 =$ 4

$6 \times 6 =$ 36

$4 \times 5 =$ _____

$3 \times 6 =$ 18

$4 \times 3 =$ 12

$30 \div 6 =$ 5

Count the number of questions you answered.
If you counted 13, you answered all the questions with facts of 3 or 6.

**2. a)** What is the greatest answer you found? 42

**b)** Write a fact of 6 with an answer that is greater. 6 x 8 = 48 or 6 x 9 = 54

**3. a)** What is the least answer you found? 4

**b)** Write a division by 3 fact with an answer that is less. 9 ÷ 3 = 3, 6 ÷3 = 2, or 3 ÷ 3 =1

**At-Home Help**

Facts you know can help you to find facts you don't know.

If you know $3 \times 6 = 18$,
then $3 \times 7 = 18 + 3$
$= 21$

Counting on from a fact you know is a useful strategy to find a fact you can't remember.


Copyright © 2004 Nelson

# 9 Subtracting Strategy: Facts with 9

**Goal** **Use counting patterns to multiply and divide with 9.**

**1.** Complete the table.

| Fact of 9 | Fact of 10 | Subtraction |
|---|---|---|
| $1 \times 9$ | $1 \times 10 = 10$ | $10 - 1 = 9$ |
| $2 \times 9$ | $2 \times 10 =$ 20 | $20 - 2 =$ 18 |
| 3 x 9 | 3 x 10 = 30 | 30 - 3 = 27 |
| 4 x 9 | 4 x 10 = 40 | 40 - 4 = 36 |
| 5 x 9 | 5 x 10 = 50 | 50 - 5 = 45 |
| 6 x 9 | 6 x 10 = 60 | 60 - 6 = 54 |
| 7 x 9 | 7 x 10 = 70 | 70 - 7 = 63 |
| 8 x 9 | 8 x 10 = 80 | 80 - 8 = 72 |

**At-Home Help**

To multiply by 9, multiply the number by 10 and then subtract the number.

For example, $5 \times 9$ is the same as $5 \times 10 - 5$.

**2.** Use the subtraction strategy to find each product.

**a)** $4 \times 9 =$ 36 **d)** $2 \times 9 =$ 18 **g)** $5 \times 90 =$ 450

**b)** $5 \times 9 =$ 45 **e)** $8 \times 9 =$ 72 **h)** $9 \times 200 =$ 1800

**c)** $9 \times 3 =$ 27 **f)** $7 \times 9 =$ 63 **i)** $9 \times 6000 =$ 54 000

**3.** Gary has 9 baseball cards. Soo has 6 times as many cards.
How many cards does Soo have?

54 cards

**4.** Sara saved 3 box tops. James saved 9 times as many box tops.
25 box tops are needed for a prize.
Has James saved enough box tops to get a prize?

yes

Copyright © 2004 Nelson

CHAPTER 6

# 10 Number Neighbours: Facts with 7 and 8

**Goal** **Use facts you know to multiply and divide with 7 and 8.**

**1.** Use the given fact to complete the other 2 facts.

**a)** $8 \times 3 = 24$ $8 \times 2 =$ 16 $8 \times 4 =$ 32

**b)** $7 \times 6 = 42$ $7 \times 5 =$ 35 $7 \times 7 =$ 49

**c)** $8 \times 7 = 56$ $8 \times 6 =$ 48 $8 \times 8 =$ 64

**d)** $7 \times 4 = 28$ $7 \times 3 =$ 21 $7 \times 5 =$ 35

**e)** $8 \times 5 = 40$ $8 \times 4 =$ 32 $8 \times 6 =$ 48

**f)** $7 \times 8 = 56$ $7 \times 7 =$ 49 $7 \times 6 =$ 42

**At-Home Help**

Using a fact you know and then adding or subtracting can help you to find facts you don't know.

Knowing $7 \times 7$ helps you to find the neighbour facts, $7 \times 8$ and $7 \times 6$.

$7 \times 7 = 49$
$7 \times 8 = \blacksquare$ $49 + 7 = 56$
$7 \times 6 = \blacksquare$ $49 - 7 = 42$

**2.** Divide.

**a)** $28 \div 7 =$ 4 **c)** $35 \div 5 =$ 7

**b)** $48 \div 8 =$ 6 **d)** $72 \div 8 =$ 9

**3.** Multiply.

**a)** $7 \times 60 =$ 420 **c)** $8 \times 90 =$ 720

**b)** $8 \times 500 =$ 4000 **d)** $7 \times 400 =$ 2800

**4.** 36 stickers are shared evenly among 9 friends.
How many stickers does each person receive?

4 stickers

**5.** Paulette walks 6 km each day.
How many kilometres does she walk in 1 week?

42 km


Copyright © 2004 Nelson

# Test Yourself

**Circle the correct answer.**

**1.** There are 6 paintbrushes in each of 7 pots.
How many paintbrushes are there altogether?

**A.** 13 **B.** 1 **C.** 42 **D.** 54

**2.** Ravi hands out 42 pieces of paper to 6 students.
Each student gets the same amount of paper.
How many pieces of paper does each student get?

**E.** 8 **F.** 48 **G.** 36 **H.** 7

**3.**

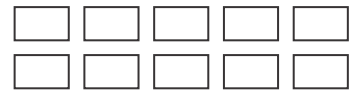

The paint tables are arranged like this.
Which equation matches this array?

**A.** $2 \times 5 = 10$ **B.** $5 + 2 = 10$ **C.** $10 \times 1 = 10$ **D.** $10 - 5 = 2$

**4.** There are 600 crayons in each bin.
How many crayons are in 5 bins?

**E.** 30 **F.** 300 **G.** 3000 **H.** 1100

**5.** Lance, Alice, and Rami painted 24 pictures.
Each student painted the same number of pictures.
How many pictures did each student paint?

**A.** 8 **B.** 12 **C.** 27 **D.** 72

**6.** The art room has 8 tables. Each table seats 6 students.
How many students can sit at the tables in the art room?

**E.** 14 **F.** 48 **G.** 54 **H.** 2

**7.** 6 tables seat 6 students each.
How many students will there be if 7 tables are filled?

**A.** 36 **B.** 42 **C.** 30 **D.** 19

**8.** A group of 8 students made 72 decorations.
Each student made the same number of decorations.
How many decorations did each student make?

**E.** 9 **F.** 8 **G.** 10 **H.** 80

Copyright © 2004 Nelson